# Telling the Time to Half-Past

Underneath each clock, write the time shown.

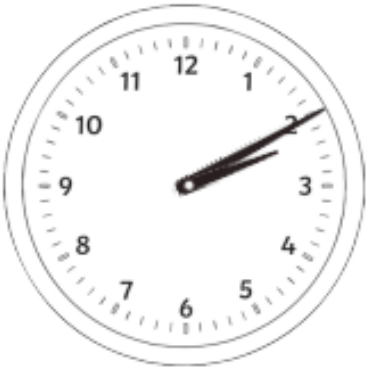

E.g. 10 minutes past 2.

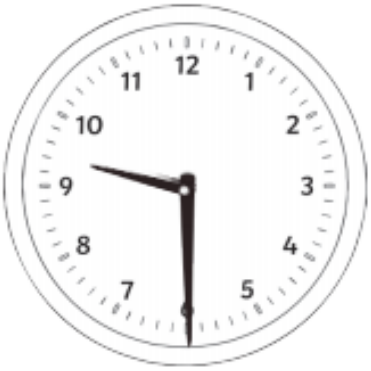

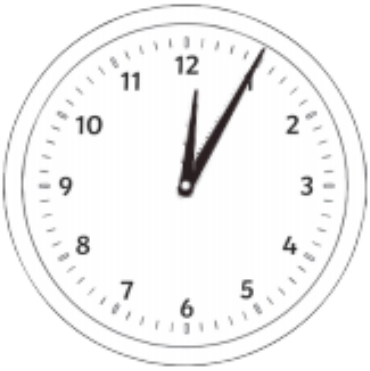

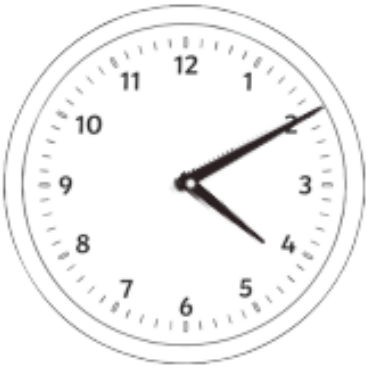

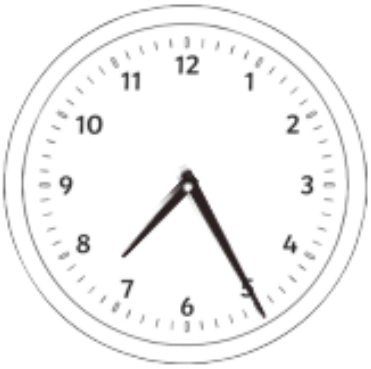

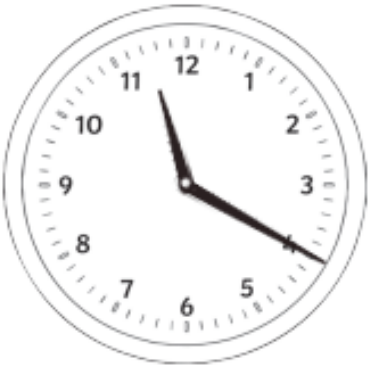

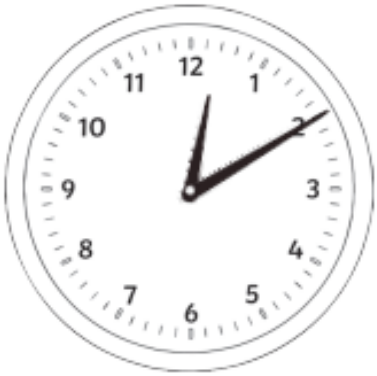

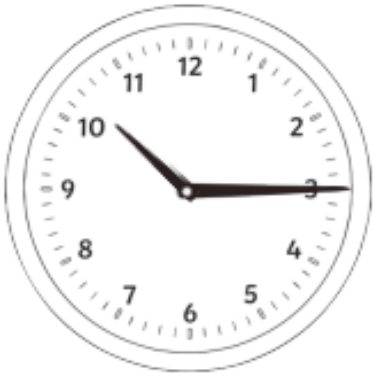

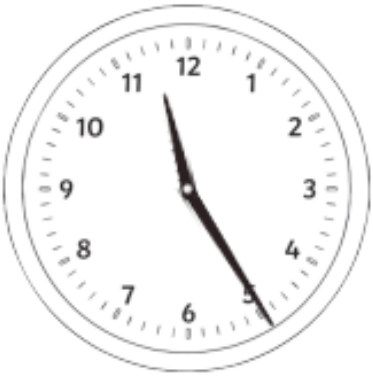

# Telling the time to half-past

Draw the following times onto the clocks below.

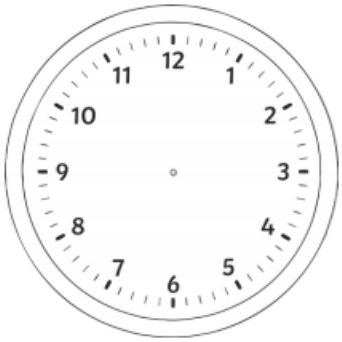

Quarter past 11

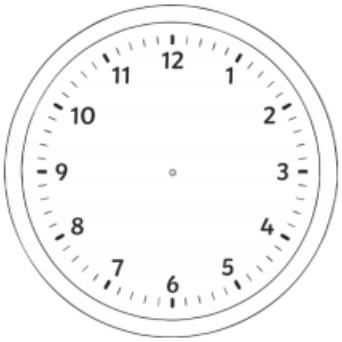

Half past 2

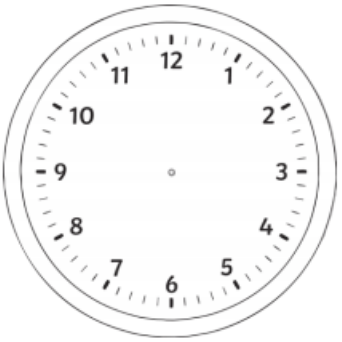

Five past 9

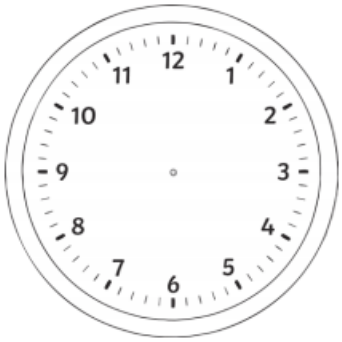

Twenty past 8

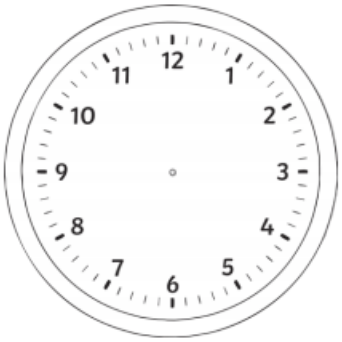

Ten past 3

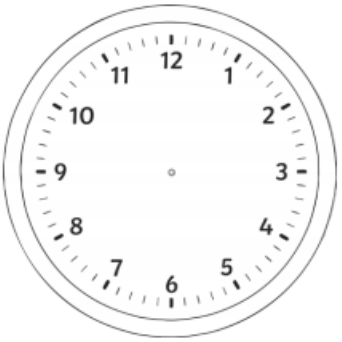

Twenty five past 1

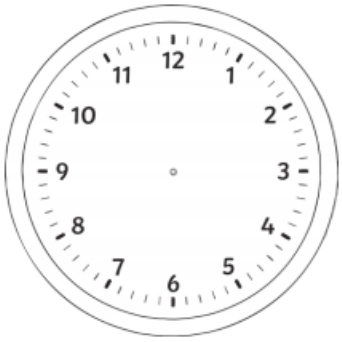

Five past 6

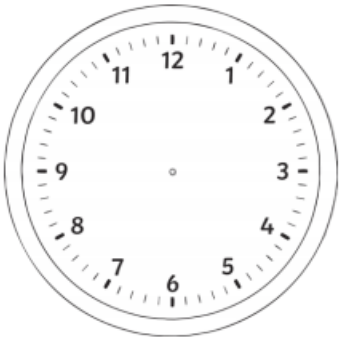

Ten past 10

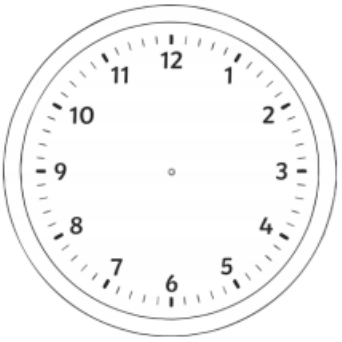

Twenty past 5